CHEM 3.5 Worksheet 8 Carboxylic acid & acyl chloride Name _____

Question One- Complete the following table

Name	Structure	Functional group
Methanoic acid		
	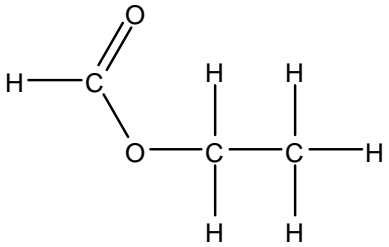	
3-methyl butanoyl chloride		
	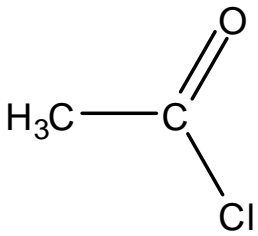	
Propan-1,2,3-triol		
	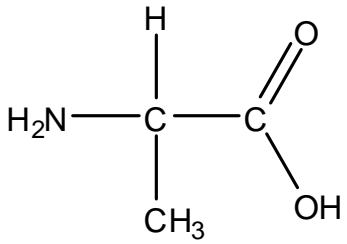	

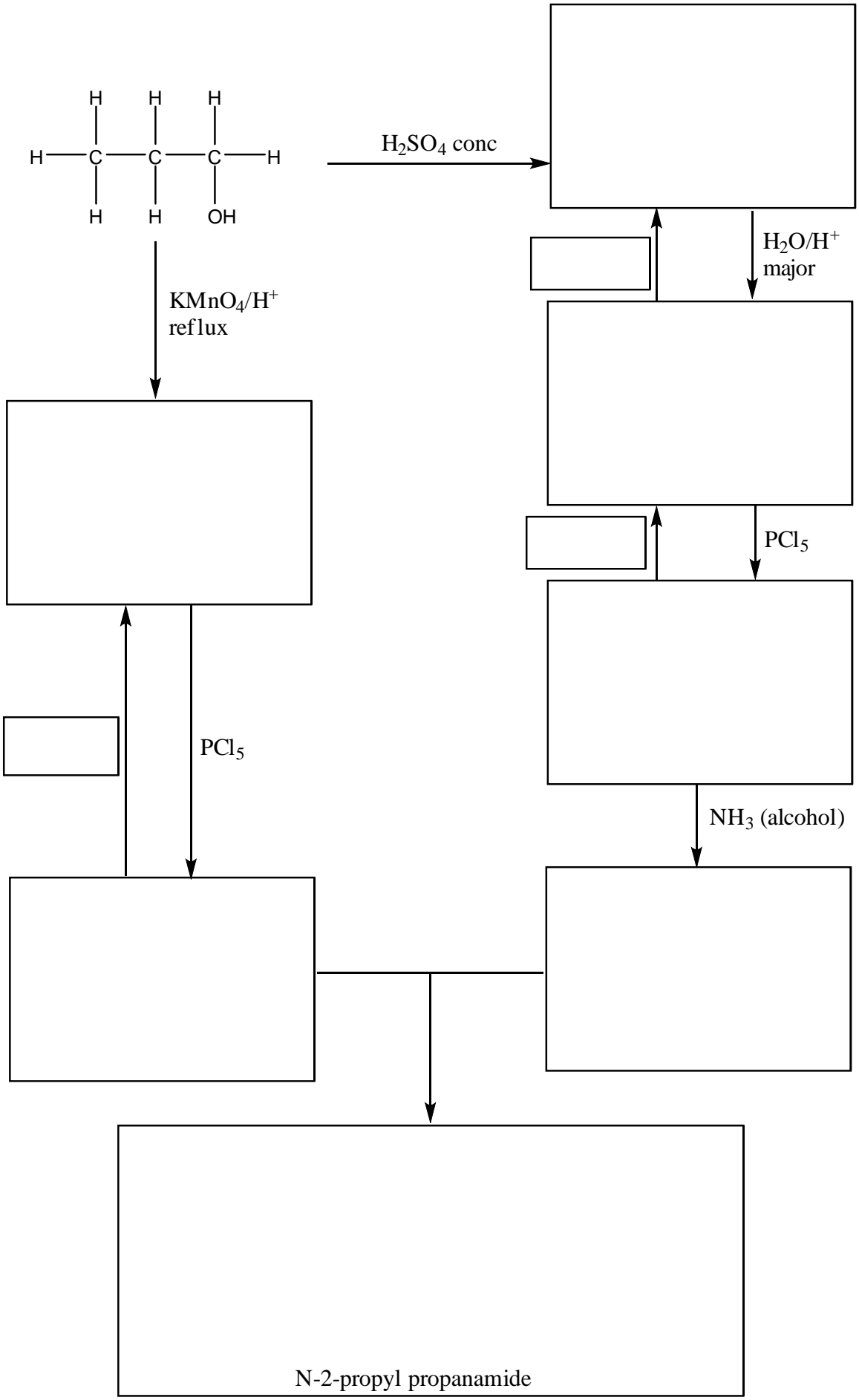

Question Two- Complete the reaction scheme