CHEM 3.5 Worksheet 8 Carboxylic acid & acyl chloride Name _____

Question One- Complete the following table

Name	Structure	Functional group
Methanoic acid	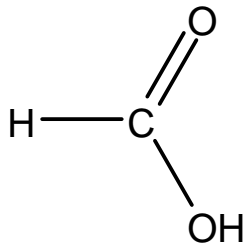	Carboxylic acid
Ethyl methanoate	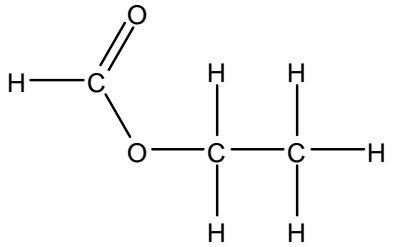	Ester
3-methyl butanoyl chloride	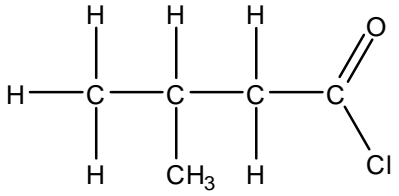	Acyl chloride
Ethanoyl chloride	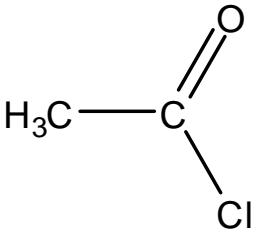	Acyl chloride
Propan-1,2,3-triol	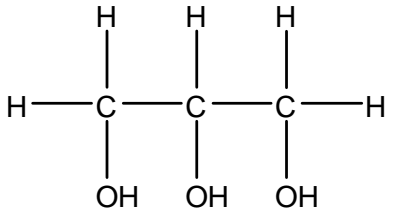	Alcohol
2-amino propanoic acid	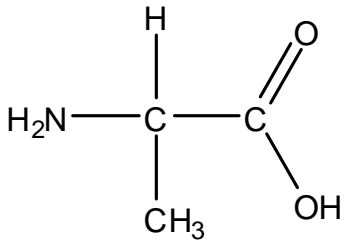	Amine and carboxylic acid

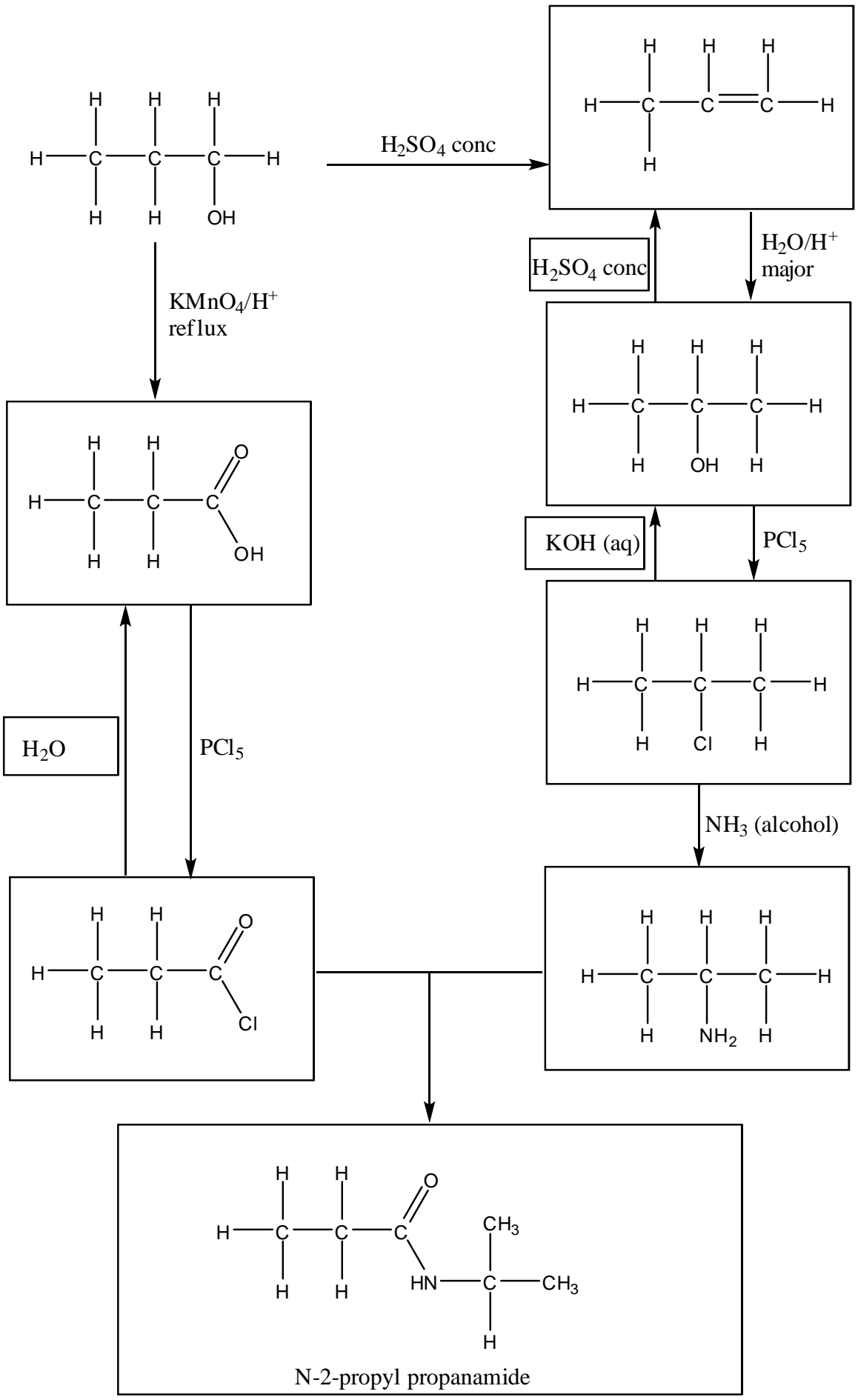

Question Two- Complete the reaction scheme